<u>Finding my Food</u>: Agriculture Fish and Food in BC

Middle/Secondary

Name: _____

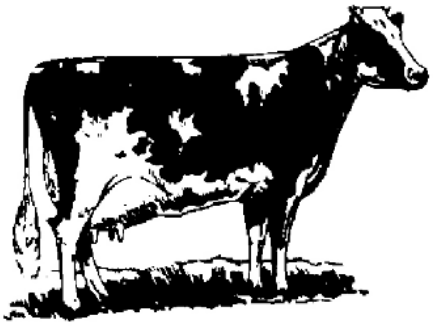

<u>Instructions:</u>

Complete this handout using the Agriculture, Fish and Food in BC Map.

[A] – Fill in the Blanks:

#1 – The Fraser River runs from the city of Vancouver to the city of _____.

#2 – The most northern city where beef is grown is called _____.

#3 – What % of land in BC in suitable for agriculture? _____.

#4 –

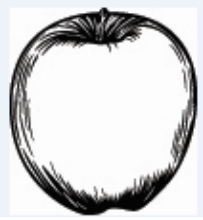

Which lake is surrounded by the most Apple Orchards? _____.

#5 – In the Georgia Strait, you will find: _____, _____, and _____.

#6 – Two provincial symbols included on this map are _____, and _____.

#7 -

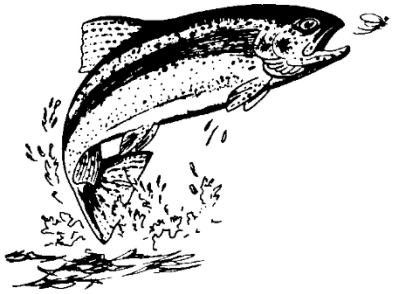

The three commodities grown in Bella Coola are: _____, _____, and _____.

[C] – Answer in complete sentences:

#1 – Why is it important for students to know what kinds of commodities are grown locally?

_____

_____

_____

#2 – How can students help keep BC's farming and agriculture industry strong?

_____

_____

_____

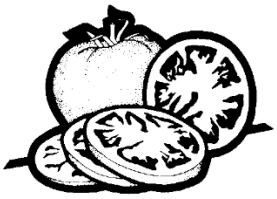

[B] - True or False:

_____#1 – Most greenhouse vegetables are grown in Northern BC because the cold weather is perfect for growing under glass.

_____#2 – In Golden, BC they do a lot of Fish Farming in their numerous lakes and rivers.

_____#3 - Most agriculture happens in the Southern part of the province because of the perfect soil, climate, and access to water.

_____#4 – They fish for salmon in Salmon Arm.

_____#5 – There is not much farming happening in Revelstoke since it is surrounded by mountains.

_____#6 –

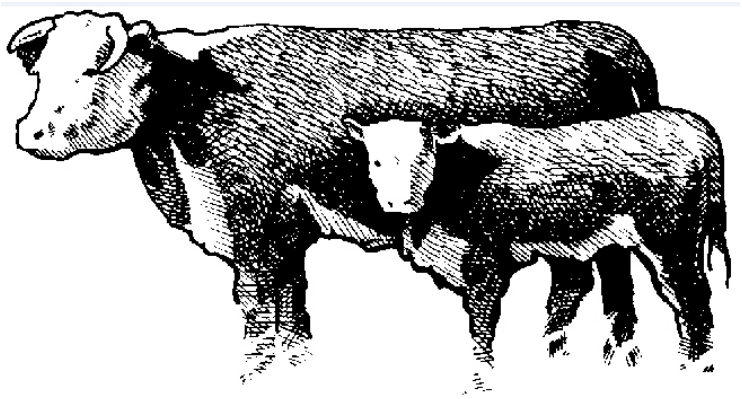

Beef cattle are raised mainly in the interior because it is rich in rangelands; shrublands, woodlands, wetlands, and deserts that are grazed by livestock.

[D] – Sketching

#1 - Out of all the commodities grown in BC, what are your favourite four to eat? Draw and Label below.

1. _____ 2. _____ 3._____ 4._____

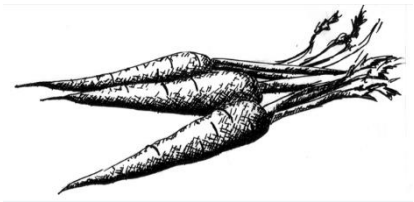

#2 –

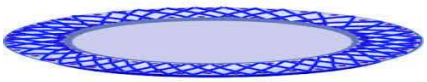

If you were to only eat foods grown in your city and in the two cities nearest to your city, what would your daily meals look like? Draw and Label in the plates below.

Breakfast:

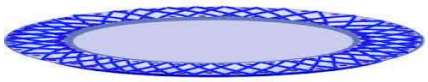

Lunch:

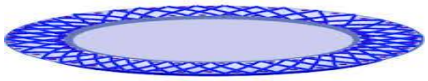

Dinner: